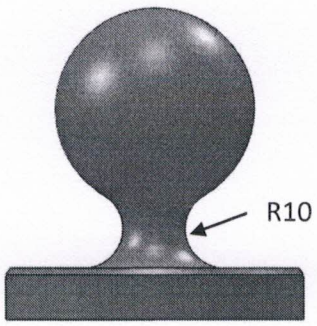

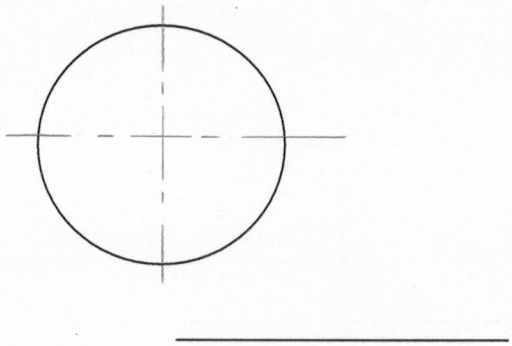

Draw an arc of a given radius tangent to an arc and a line

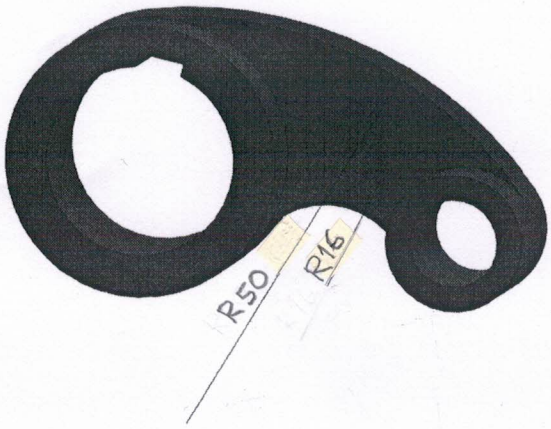

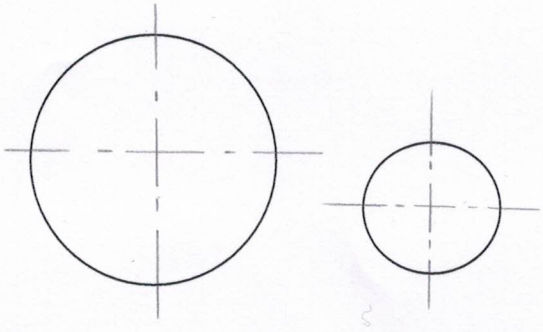

Draw a concave arc and a convex arc of given radii tangent to two arcs.

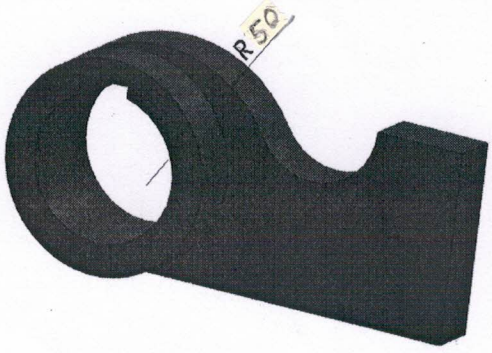

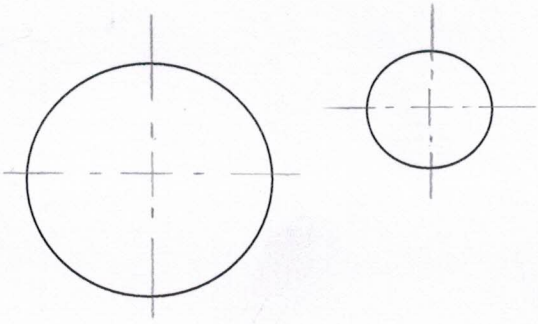

Draw an arc of given radius tangent to two circles

Drawn by		ENGINEERING GRAPHICS	UNIVERSITY OF GAZİANTEP MECH. ENG. DEPT.	
Date				
Control			Drawing No	
Scale				